TRAVAIL A DISTANCE CP LUNDI 7 SEPTEMBRE 2020

MATHEMATIQUES : Dénombrer / Compléter des collections

1

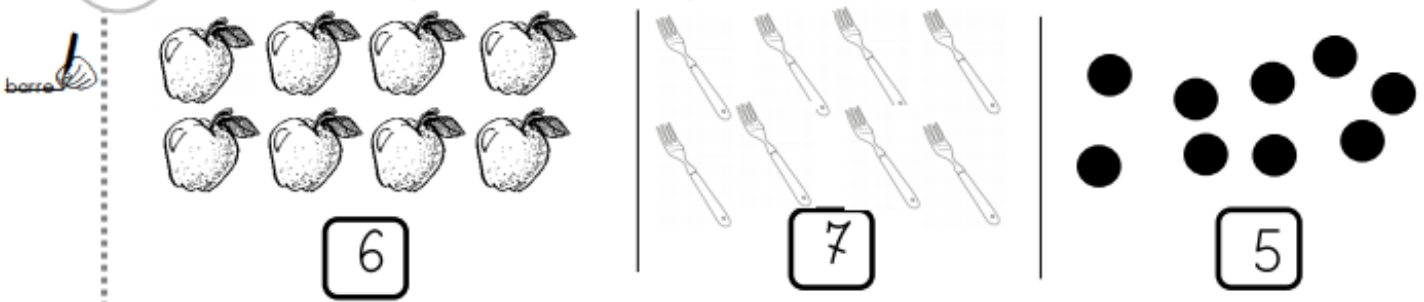

Barre ce qui est en trop.

2

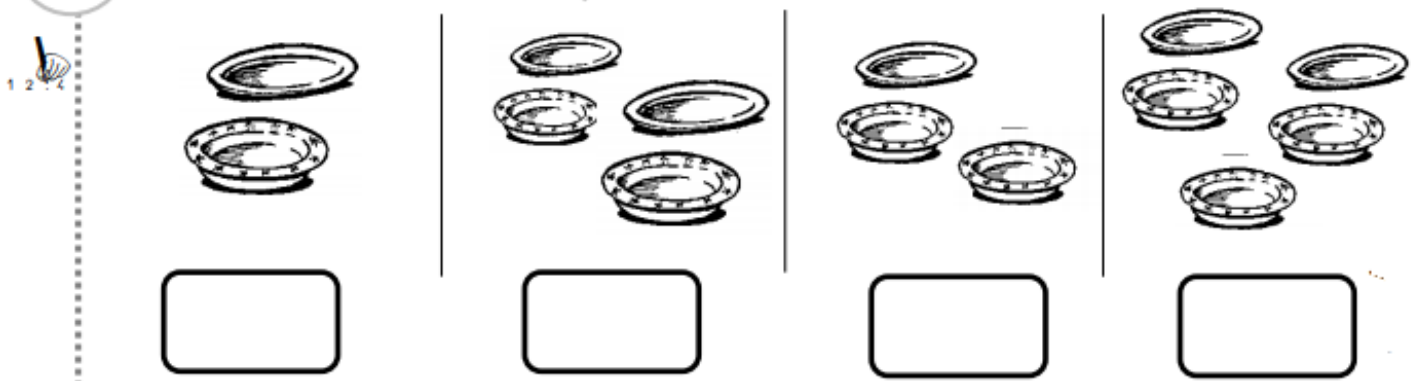

Ecris le nombre de fourchettes nécessaires.

3

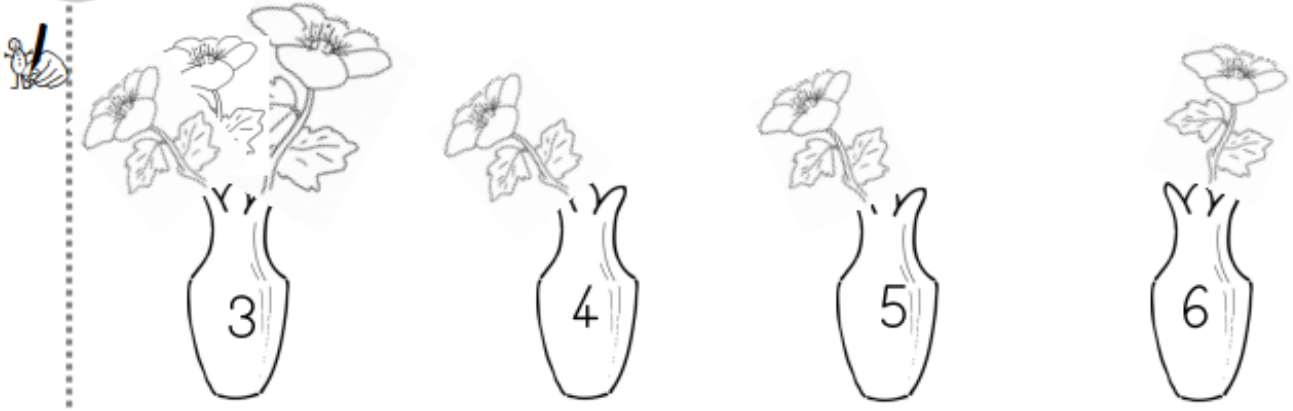

Je dessine le bon nombre de fleurs.

1 Dessine celui qui manque.

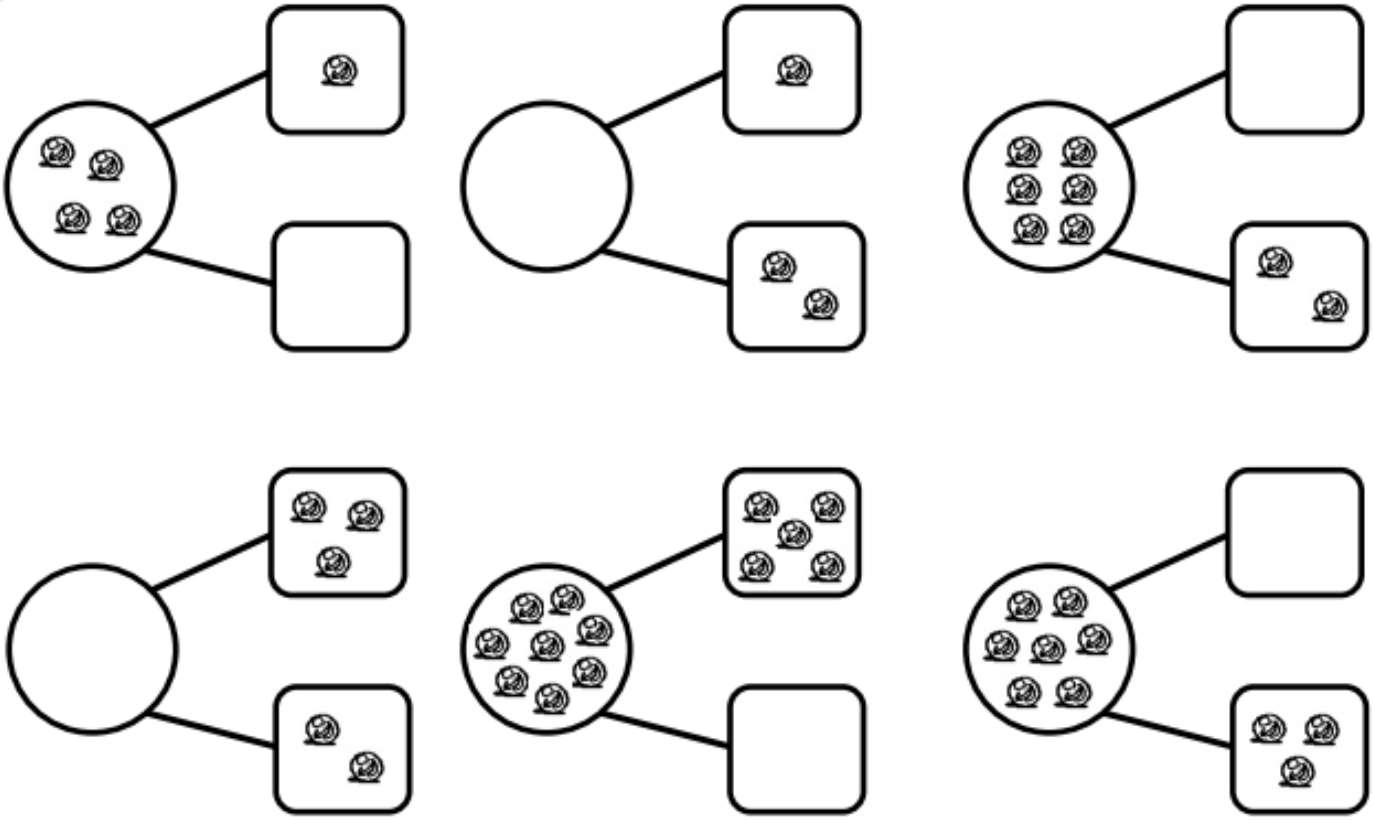

2 Dessine le nombre total de billes dans la boite.

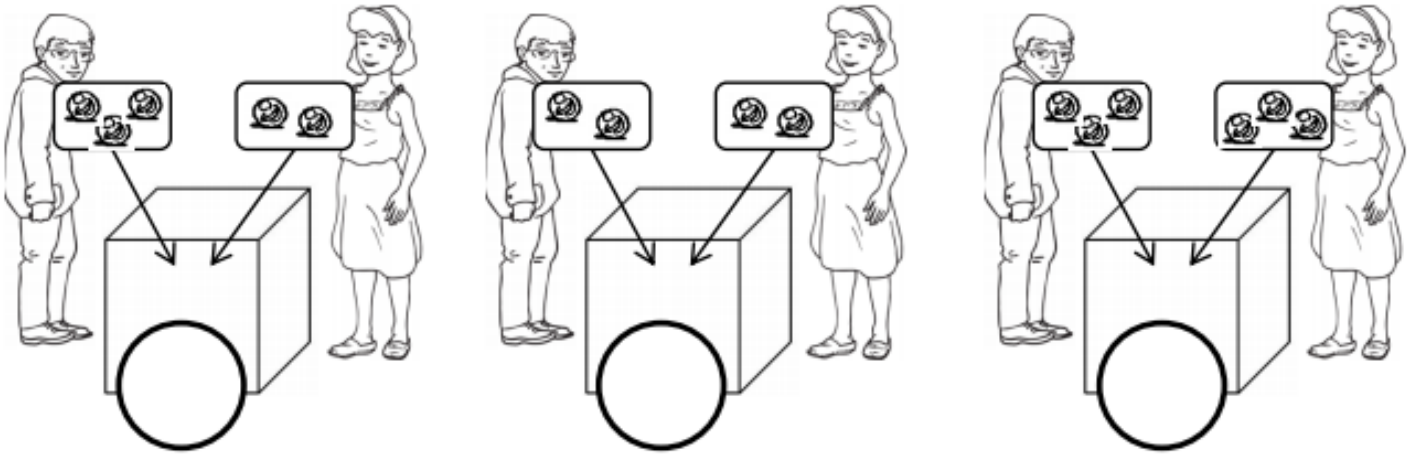